

Name : _____

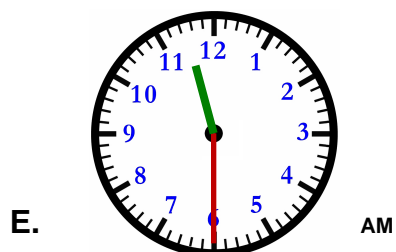



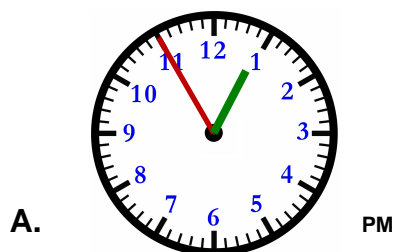
Score : _____

Teacher : _____

Date : _____

Matching Digital and Analog Clocks

Match the letter of each analog clock to a digital clock based on the time shown.



Name : _____

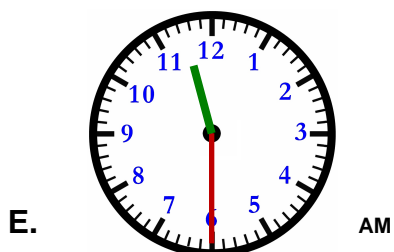
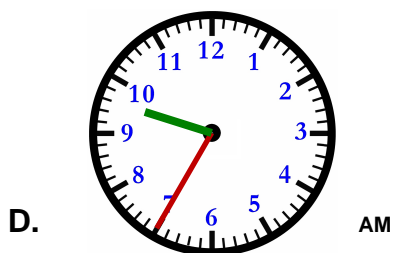


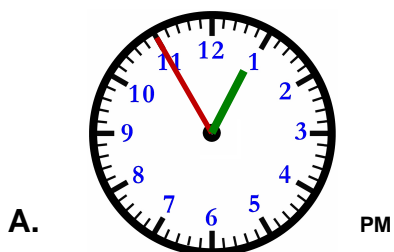
Score : _____

Teacher : _____

Date : _____

Matching Digital and Analog Clocks

Match the letter of each analog clock to a digital clock based on the time shown.



D.



B.



A.



E.



C.

